© 2002

Product of Australia

Let's Draw Symbols

by Beatrice Wilder

Contents

Sheet 1	Basic Information about Symbols
Sheet 2	Treble Clefs
Sheet 3	Bass Clefs
Sheet 4	Trace Six
Sheet 5	Connections
Sheet 6	Wordsearch
Sheet 7	Five Rests
Sheet 8	Sharps, Flats, Naturals
Sheet 9	Quiz
Sheet 10	Crossword
Sheet 11	Drawing Big Symbols
Sheet 12	Drawing Small Symbols
Sheet 13	A Little Revision

Copyright © Beatrice Wilder 2002
Published in 2002 by **Music Fun**
Reprinted in 2007

P.O. Box 342 Katoomba NSW 2780
19 Millyard Lane Katoomba 2780

Phone: (02) 4782 3073
Fax: (02) 4782 6362
Email: info@musicfun.com.au
Web: www.musicfun.com.au

Let's Draw Symbols
Sheet 1

Basic Information about Symbols

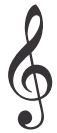

treble clef
also called a G clef

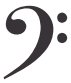

bass clef
also called an F clef

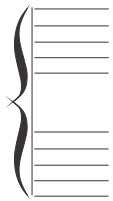

brace
This is really a brace and bracket
The brace is the upright line and the bracket curls around it.
It tells us that the notes on both staves are to be played at the same time.

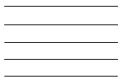

staff or stave
The five lines on which we write music

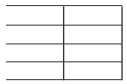

bar lines
The upright lines dividing sections (bars) of music

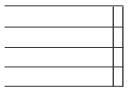

double bar lines
two upright lines to mark the end of a section or a piece of music

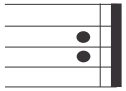

repeat sign
these dots tell us to repeat a section of music

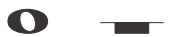

semibreve (or whole note)
The semibreve is the longest note in general use. The **semibreve rest** is in the shape of a box hanging below the fourth line of the staff.

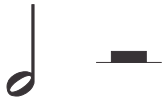

minim (or half note)
A minim is played for half the time of a semibreve. The **minim rest** is in the shape of a box sitting on the third line of the staff.

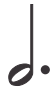

dotted minim
A dot placed after any note makes it longer by half of its own value.

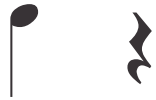

crotchet (or quarter note)
A crotchet is played for half of the time of a minim. The distinctive **crotchet rest** is to its right.

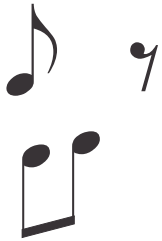

quaver (or eighth note)
A quaver is played for half of the time of a crotchet. Its rest is to its right. Two or more quavers are joined by a beam.

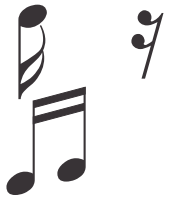

semiquaver (or 16th note)
A semiquaver is played for half the time of a quaver. Its rest is to its right. Two or more semiquavers are joined by two beams.

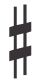

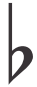

sharp
A sharp sign placed in front of a note tells us that the note must be played one semitone higher.

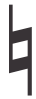

flat
A flat sign placed in front of a note tells us that the note must be played one semitone lower.

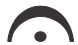

natural
A natural sign placed in front of a note tells us that a note previously altered must now be played at its original pitch.

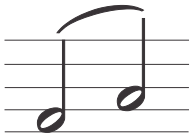

pause
A pause sign over a note tells us that the note should be held for longer than its usual value.

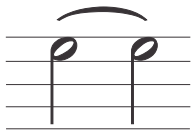

slur, or phrase line
A slur or phrase line can be drawn over two or more notes. These notes are to be played smoothly, connected together. They are usually notes of different pitch.

tie
Notes which are connected by a tie are always of the same pitch. These notes are 'tied' together and are played as one note, held for their combined values.

Let's Draw Symbols
Sheet 2

Name .....

Treble Clefs

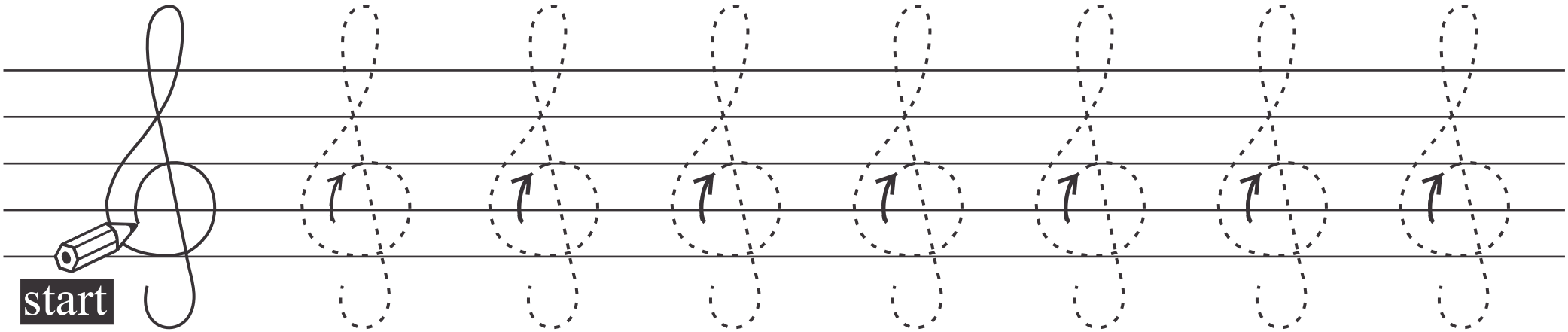

Trace the Treble Clefs starting at the arrow point. You may trace each one in a different colour.

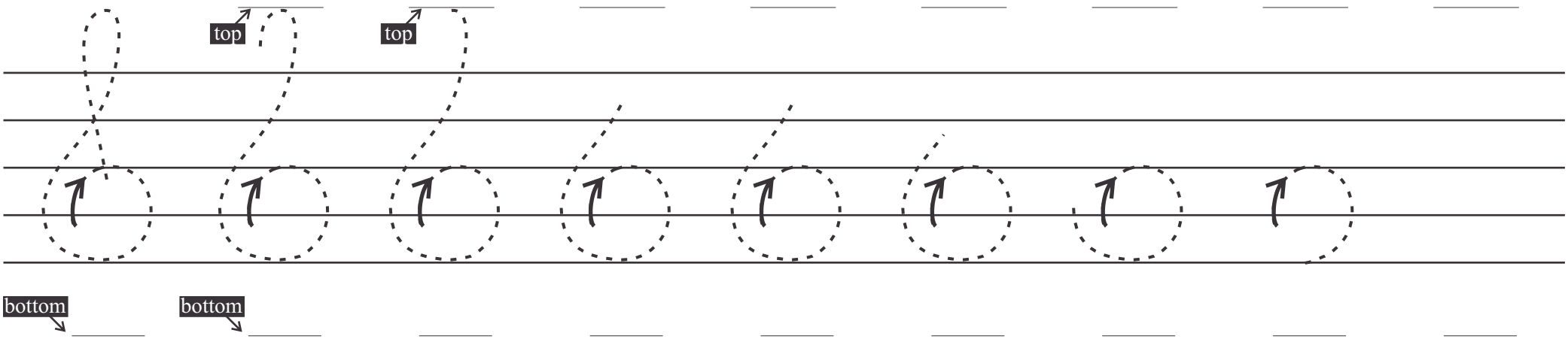

Complete these Treble Clefs. Make sure that they reach from the top line to the bottom line..

Can you draw a treble clef by yourself?

Let's Draw Symbols
Sheet 3

Name .....

Bass Clefs

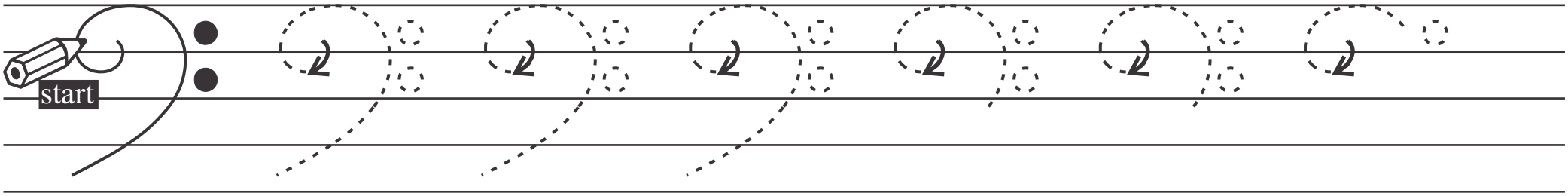

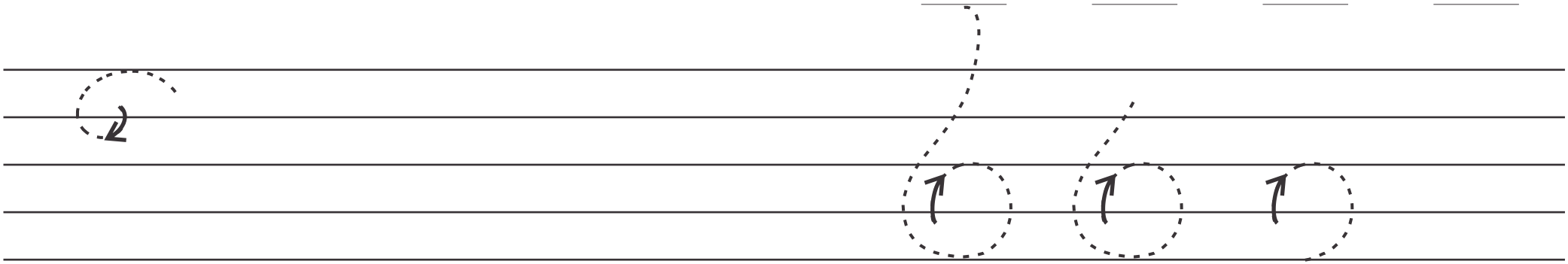

Trace the Bass Clefs starting at the arrow point. You may trace each one in a different colour.

Complete these bass clefs.

Can you draw two bass clefs without help?

Do you remember how to draw a treble clef?

Let's Draw Symbols
Sheet 5

Name .....

Wordsearch

Find words reading across or down for each of the music symbols and write the correct label for each one.

a	f	t	i	e	s	t	a	v	e	s	h
e	l	s	q	s	h	a	e	t	v	e	s
n	a	t	u	r	a	l	m	r	e	m	e
b	t	e	a	a	r	l	m	i	n	i	m
r	s	b	v	s	p	a	u	s	e	q	i
a	l	r	e	p	e	a	t	s	e	u	b
c	u	a	r	e	s	t	s	v	e	a	r
e	r	c	r	o	t	c	h	e	t	v	e
b	a	s	s	c	l	e	f	r	e	e	v
t	r	e	b	l	e	c	l	e	f	r	e

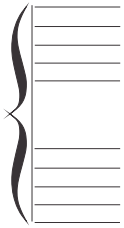
.....

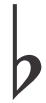
.....

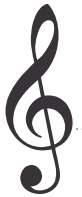
.....

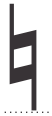
.....

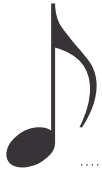
.....

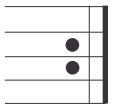
.....

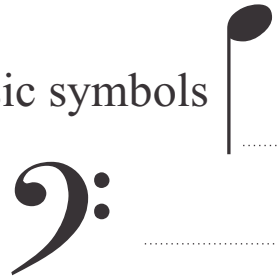
.....

.....

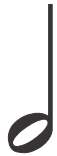
.....

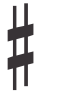
.....

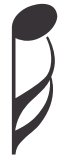
.....

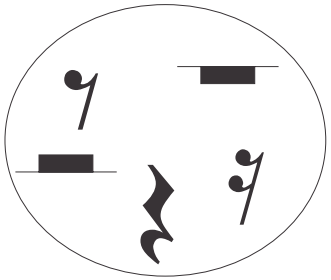

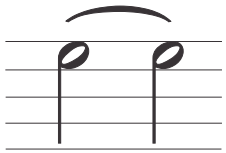
.....

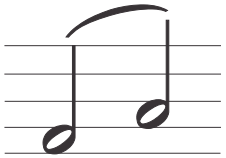
.....

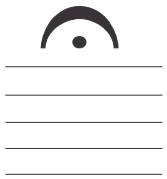
.....

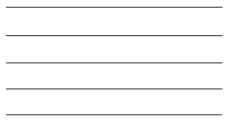
.....

Let's Draw Symbols
Sheet 4

Name .....

Trace Six

Brace

Bar lines

Double Bar lines

Treble clef

Bass clef

Time signature

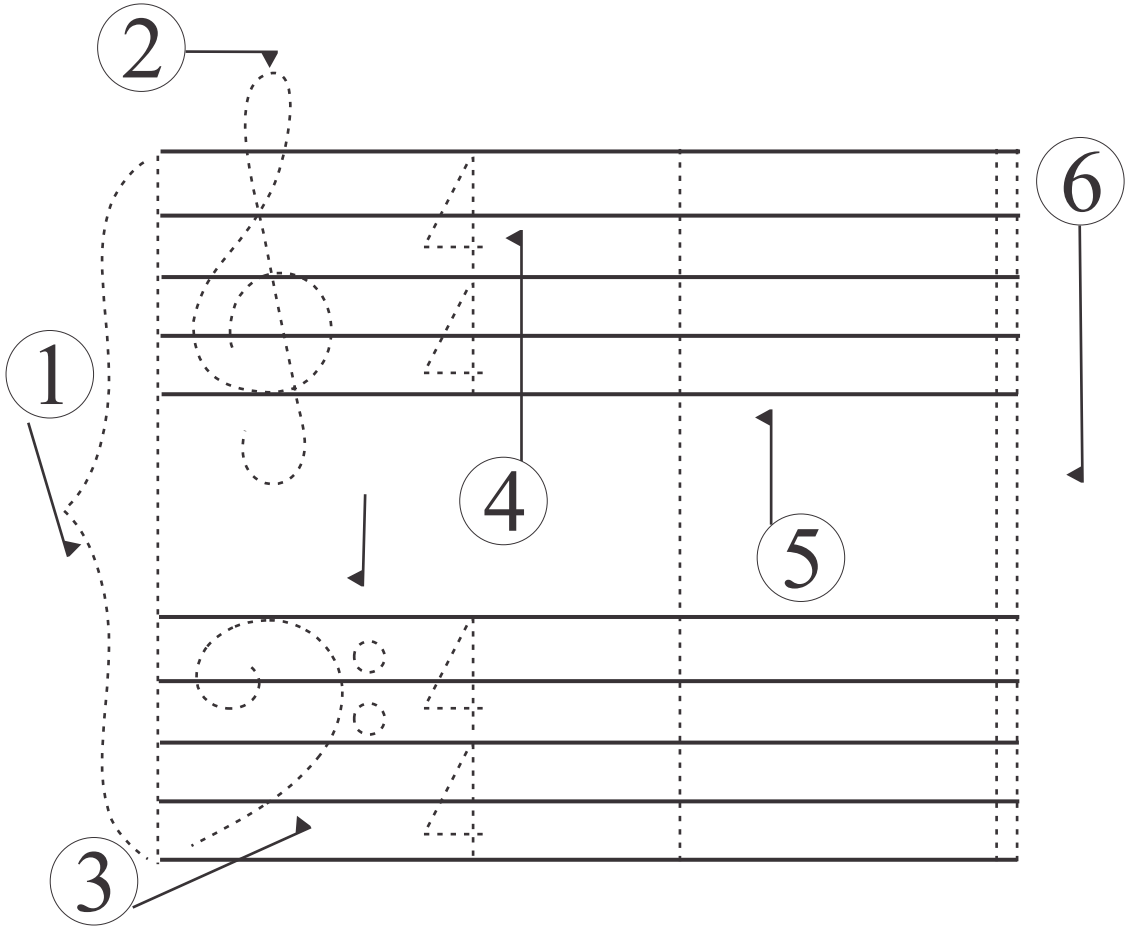

Here are six symbols for you to trace. They are:

Can you arrange them on this Grand Stave in the proper places?

Name the symbols used: 1 .....

2 ..... 3 ..... 4 ..... 5 ..... 6 .....

Let's Draw Symbols
Sheet 6

Name .....

Connections

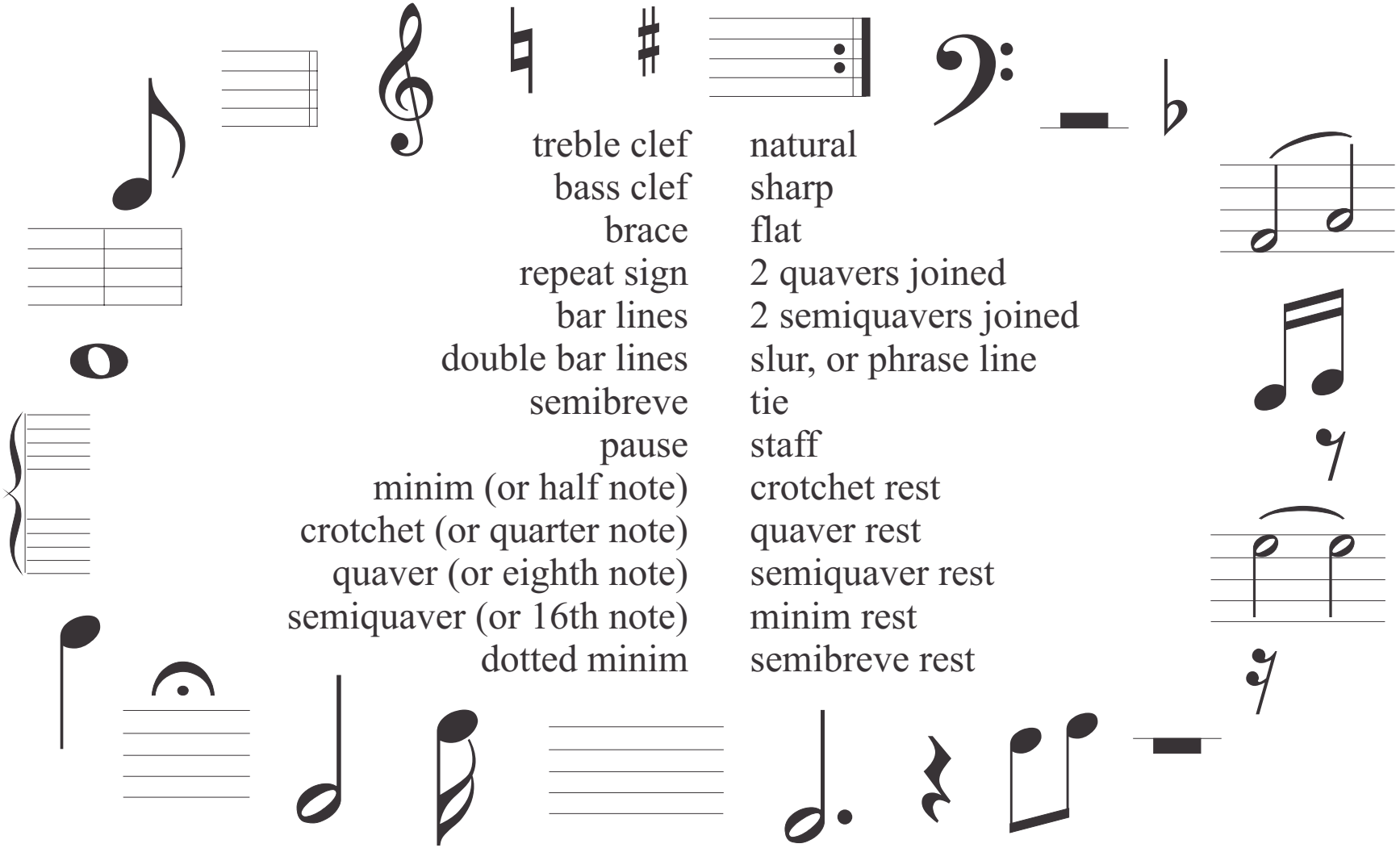

Find the words for each of the music symbols and join each word to its symbol with a straight line.

treble clef	natural
bass clef	sharp
brace	flat
repeat sign	2 quavers joined
bar lines	2 semiquavers joined
double bar lines	slur, or phrase line
semibreve	tie
pause	staff
minim (or half note)	crotchet rest
crotchet (or quarter note)	quaver rest
quaver (or eighth note)	semiquaver rest
semiquaver (or 16th note)	minim rest
dotted minim	semibreve rest

Let's Draw Symbols
Sheet 7

Name .....

Five Rests

Every note has its own rest. The rest has the same value as the note that it belongs to.
Can you recognize and draw each rest?

semibreve whole note	semibreve rest	How well can you draw semibreve rests?	Which one is correct?
minim half note	minim rest	How well can you draw minim rests?	Which one is correct?
crotchet quarter note	crotchet rest	Trace and colour these crotchet rests.	Draw a crotchet rest
quaver eighth note	quaver rest	Trace and colour these quaver rests.	Draw a quaver rest
semiquaver 16th note	semiquaver rest	Trace and colour these semiquaver rests.	Draw a semiquaver rest

Let's Draw Symbols

Sheet 8

Name .....

Sharps, Flats, Naturals

A sharp tells you to play a sound one semitone higher, a flat lowers it by one semitone.

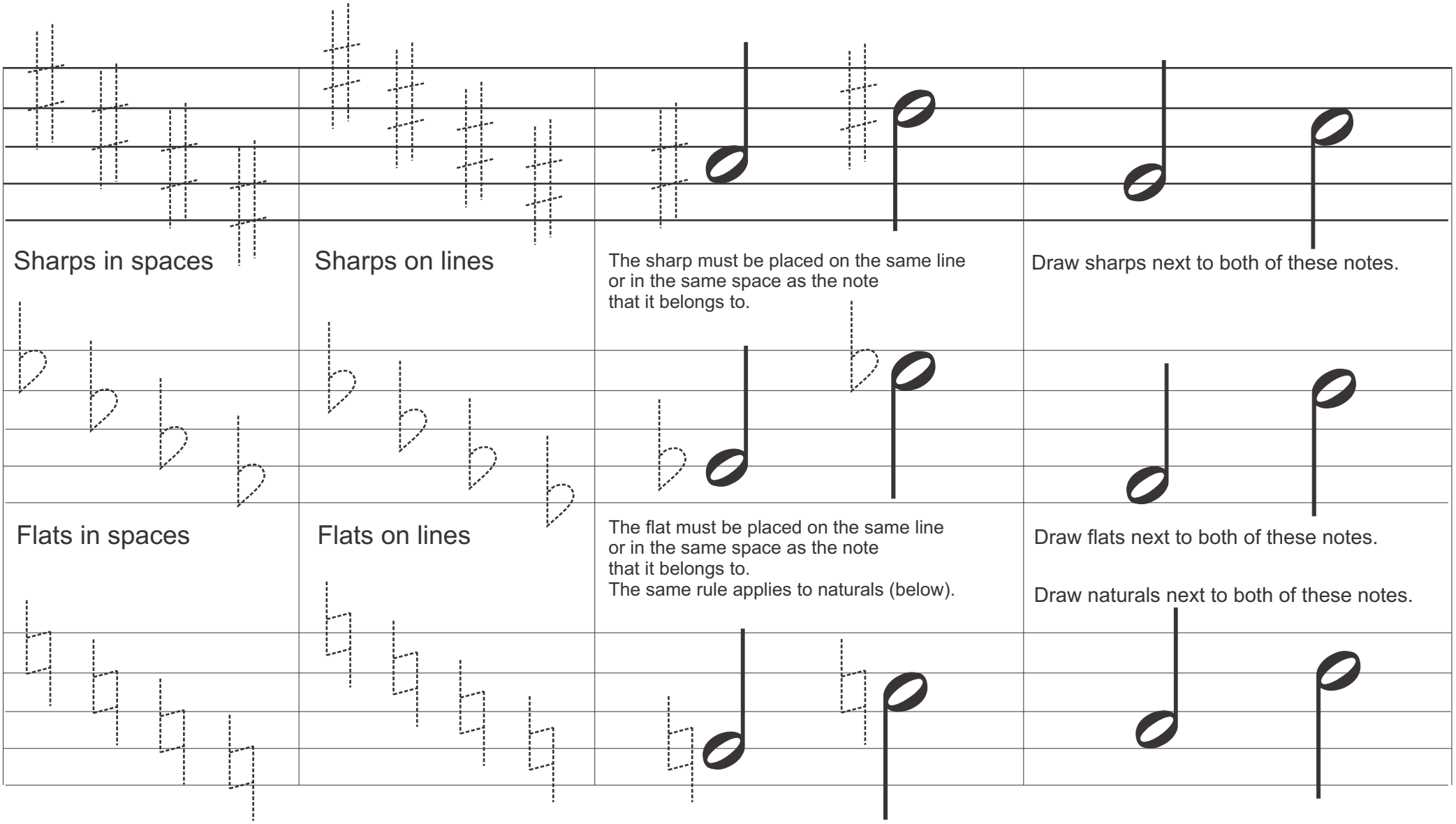

A natural sign cancels out a previous flat or sharp. Trace the sharps, flats and naturals.

Let's Draw Symbols

Sheet 9

Name .....

QUIZ

(Tick the correct answer)

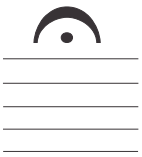

- ☐ Treble clef
- ☐ Semibreve
- ☐ Pause

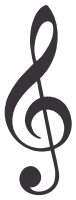

- ☐ Bass clef
- ☐ Treble clef
- ☐ Natural

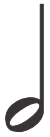

- ☐ Semibreve
- ☐ Crotchet
- ☐ Minim

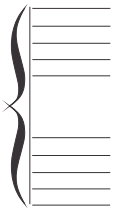

- ☐ Bass clef
- ☐ Brace
- ☐ Slur

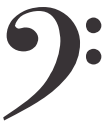

- ☐ Bass clef
- ☐ Treble clef
- ☐ Quaver

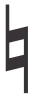

- ☐ Quaver
- ☐ Natural
- ☐ Flat

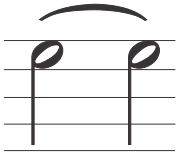

- ☐ Tie
- ☐ Semibreve
- ☐ Slur

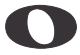

- ☐ Minim rest
- ☐ Minim
- ☐ Semibreve

- ☐ Semibreve rest
- ☐ Crotchet

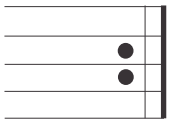

- ☐ Minim rest

- ☐ Quaver
- ☐ Minim rest

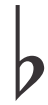

- ☐ Repeat sign

- ☐ Flat
- ☐ Natural

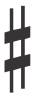

- ☐ Crotchet

- ☐ Natural
- ☐ Sharp

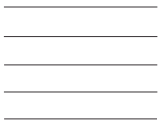

- ☐ Repeat sign

- ☐ Tie
- ☐ Staff

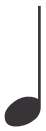

- ☐ Bar lines

- ☐ Minim
- ☐ Natural
- ☐ Crotchet

- ☐ Semibreve rest
- ☐ Minim rest

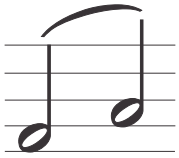

- ☐ Flat

- ☐ Tie
- ☐ Brace

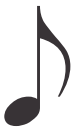

- ☐ Slur

- ☐ Quaver
- ☐ Crotchet

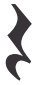

- ☐ Semiquaver

- ☐ Minim rest
- ☐ Crotchet rest
- ☐ Quaver rest

Let's Draw Symbols
Sheet 10

Name .....

QUIZ CROSSWORD

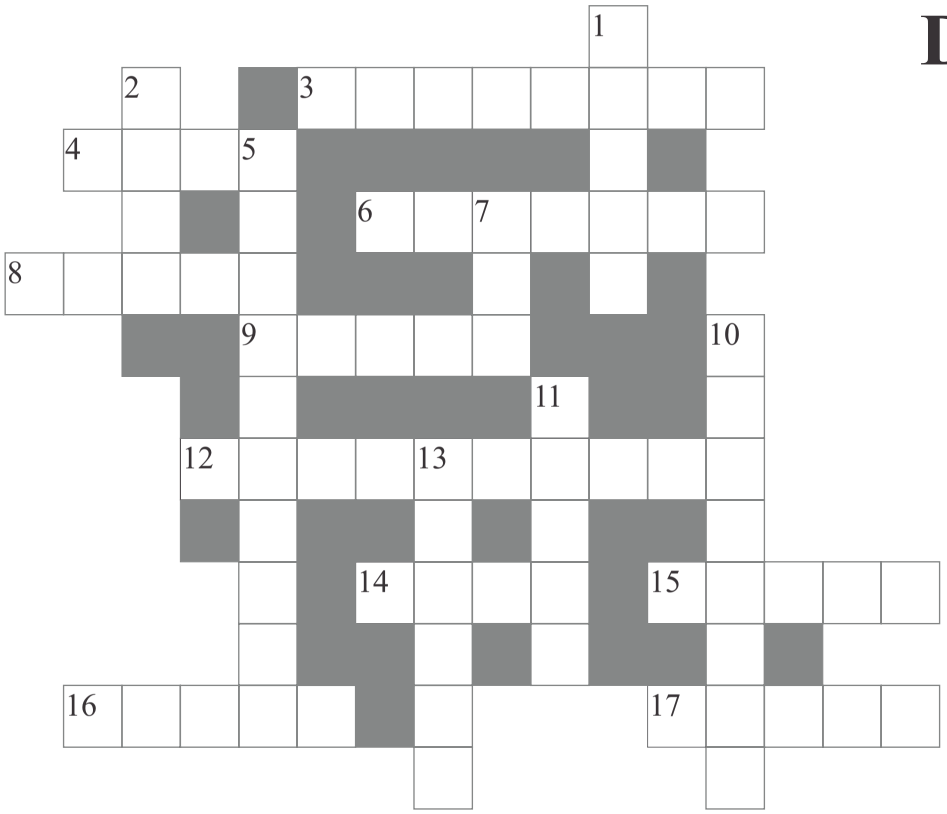

DOWN

1. 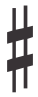

2. 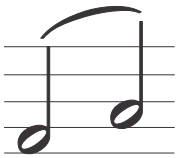

5. 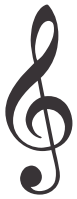

7. 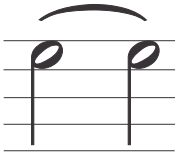

8. $\frac{3}{4}$ How many beats in each bar for this time signature?

ACROSS

3. 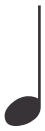

4. 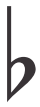

6. 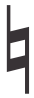

10. 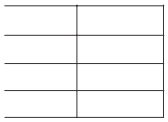

9. 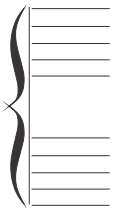

12. 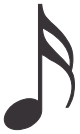

14. 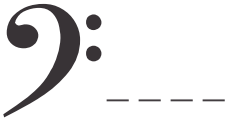 _____ clef

11. 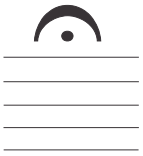

15. 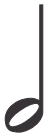

16. 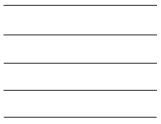

17. 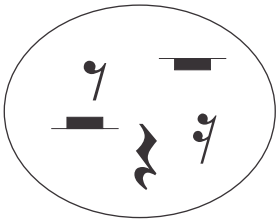

13. 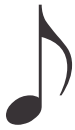

Let's Draw Symbols
Sheet 11

Name .....

Drawing BIG Symbols

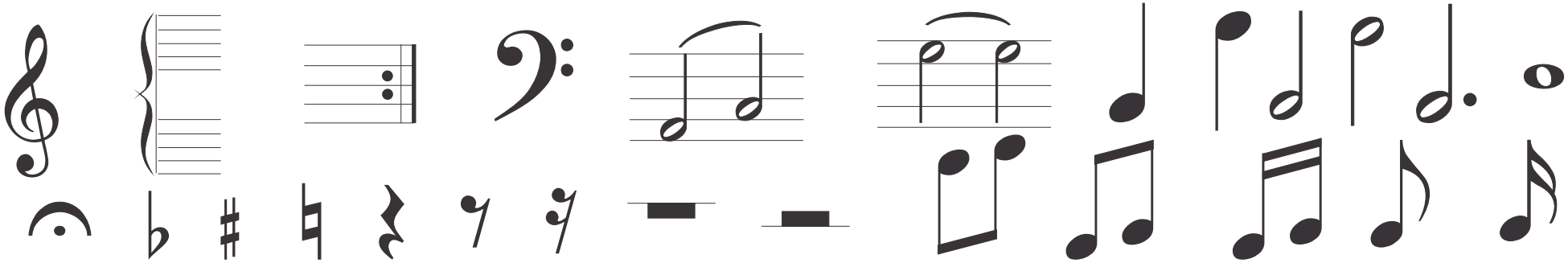

How many of the symbols below can you draw accurately on the staves above?

10 = good 15 = very good 20 = excellent 26 = brilliant

Let's Draw Symbols
Sheet 12

Name .....

Drawing SMALL Symbols

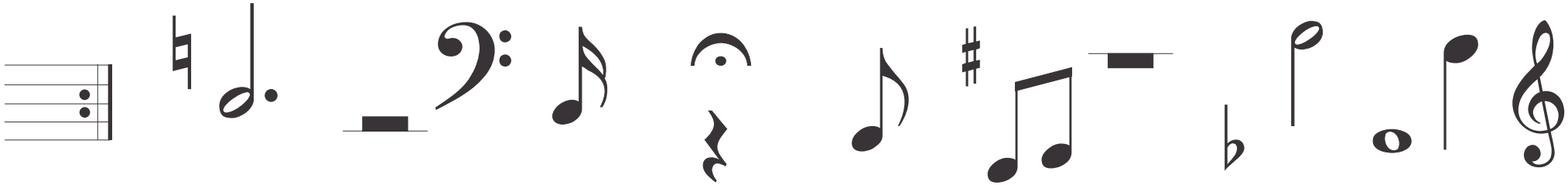

Can you draw the symbols into their boxes? Cross them out as you use them.

What is the name of the symbol that is left over. Write it here .....

Dotted minim	Natural	Treble clef	Bass clef	Crotchet rest	Whole note	Sharp	Quarter note

Pause	Flat	Half note	Semibreve rest	Eighth note	Minim rest	Two quavers	Repeat sign

Let's Draw Symbols
Sheet 13

Name .....

A Little Revision

Can you do this ..... ?

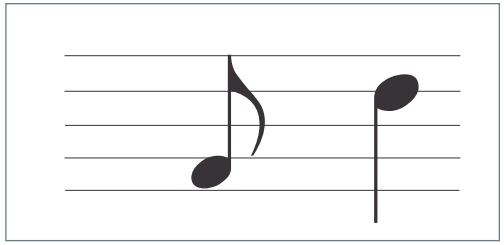

Draw a sharp next to the quaver

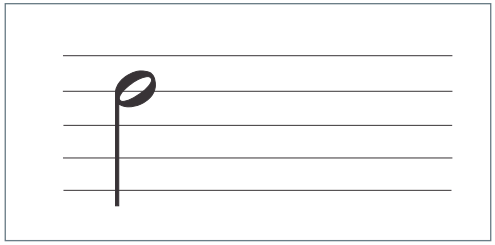

Draw the rest that belongs to this note.

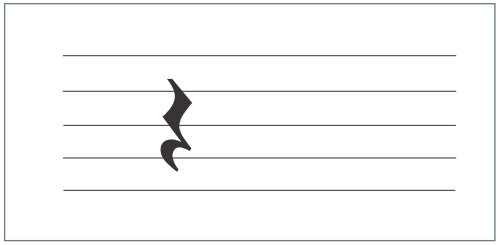

Draw the note that belongs to this rest.

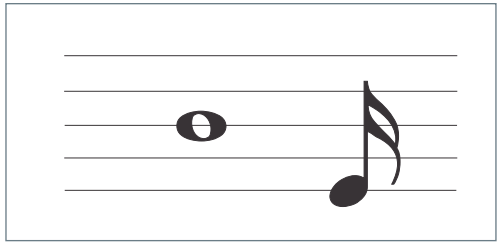

Draw a flat next to the whole note.

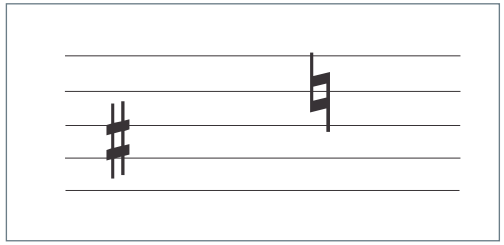

Draw a quarter note next to the sharp.

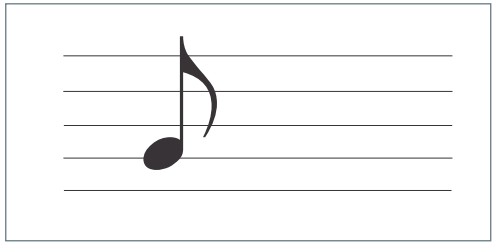

Draw the rest that belongs to this note.

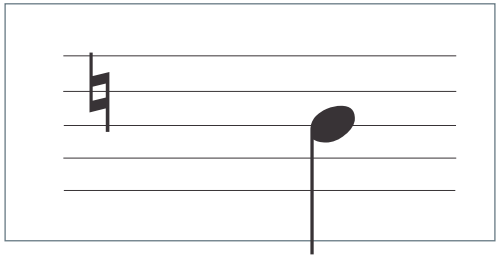

Draw a semibreve next to the natural.

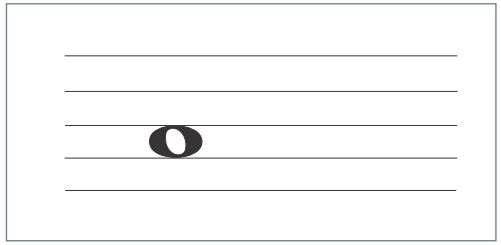

Draw the rest that belongs to this note.

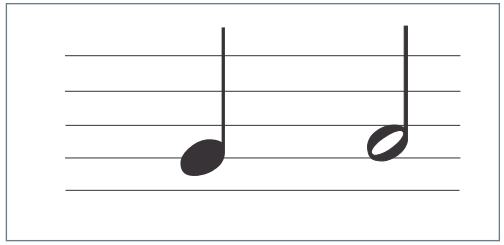

Draw a natural next to the minim.

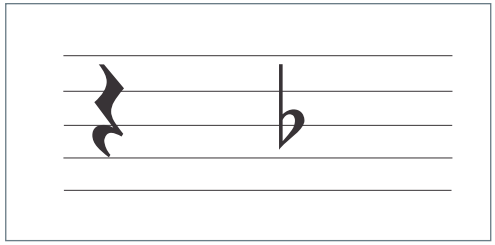

Draw a half note next to the flat.

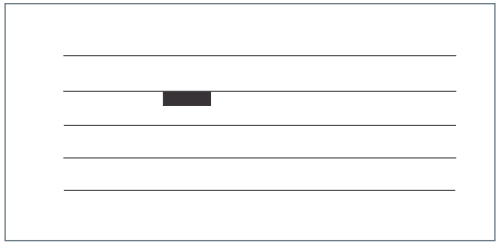

Draw the note that belongs to this rest.

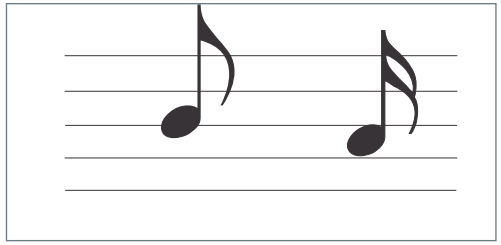

Draw a flat next to the quaver and a sharp next to the 16th note.